www.das-bastelteam.de/mathematik/geometrie/rechteck/arbeitsblaetter-flaechenberechnung

QR-Code scannen für noch mehr Arbeitsblätter!

Name:	Klasse:	Datum:

Ermittle den Flächeninhalt der Rechtecke.

1.)

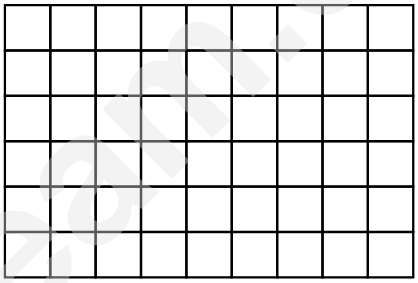

a = 98cm

Fläsche?

b = 28cm

2.)

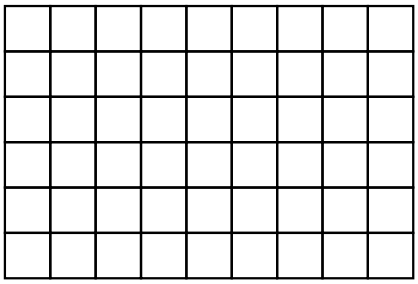

a = 85cm

Fläsche?

b = 57cm

3.)

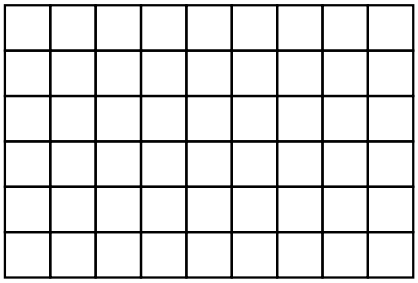

a = 85cm

Fläsche?

b = 58cm

www.bin-dann-weg.de -> Ferienwohnungen und Ferienhäuser.
www.kleinanzeigen-und-annoncen.de -> Kostenlose Kleinanzeigen deutschlandweit.

Lösungen

1.)

a = 98cm

Fläche = 2744cm²

b = 28cm

2.)

a = 85cm

Fläche = 4845cm²

b = 57cm

3.)

a = 85cm

Fläche = 4930cm²

b = 58cm