# www.das-bastelteam.de/mathematik

Übungsaufgaben Rechnen mit Bildern.

| Name: | Klasse: | Datum: |
|---|---|---|

**Aufgabe 1.**

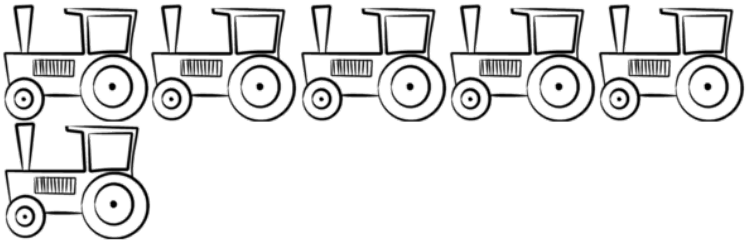

=

**Aufgabe 2.**

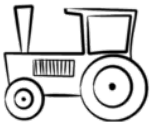

=

**Aufgabe 3.**

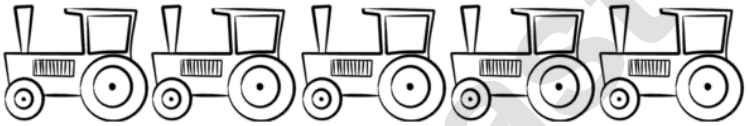

=

**Aufgabe 4.**

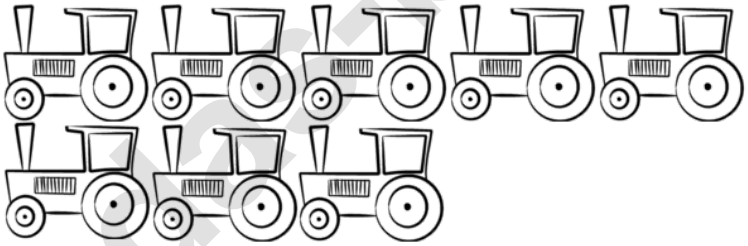

=

**Aufgabe 5.**

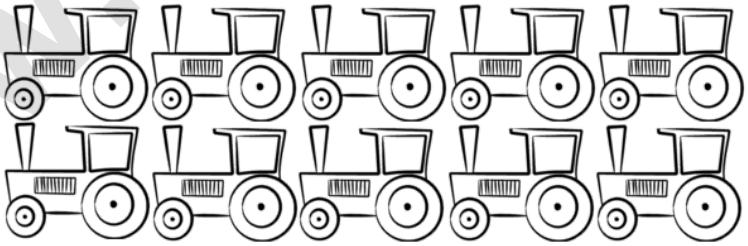

=

**Aufgabe 6.**

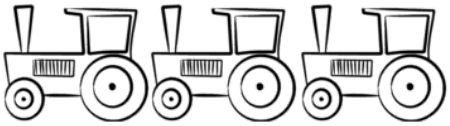

=

www.das-bastelteam.de

*www.bin-dann-weg.de -> Ferienwohnungen und Ferienhäuser.*
*www.kleinanzeigen-und-annoncen.de -> Kostenlose Kleinanzeigen deutschlandweit.*

Übungsaufgaben Rechnen mit Bildern.

**Lösungen**

**Aufgabe 1:** 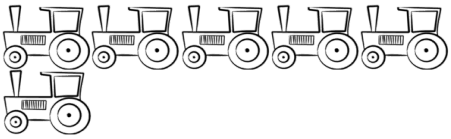 **6**

**Aufgabe 2:** 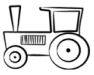 **1**

**Aufgabe 3:** 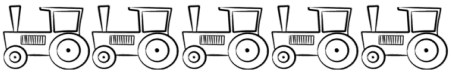 **5**

**Aufgabe 4:** 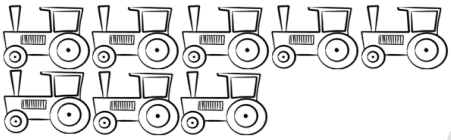 **8**

**Aufgabe 5:** 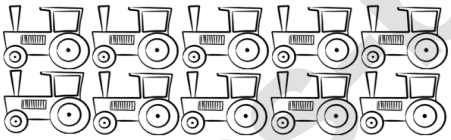 **10**

**Aufgabe 6:** 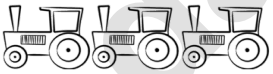 **3**

www.das-bastelteam.de

*www.bin-dann-weg.de -> Ferienwohnungen und Ferienhäuser.*
*www.kleinanzeigen-und-annoncen.de -> Kostenlose Kleinanzeigen deutschlandweit.*