www.das-bastelteam.de/mathematik

Übungsaufgaben Rechnen mit Bildern.

Name:	Klasse:	Datum:

Aufgabe 1.

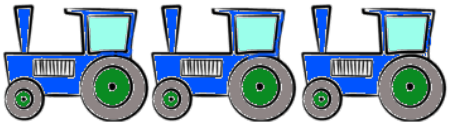

=

Aufgabe 2.

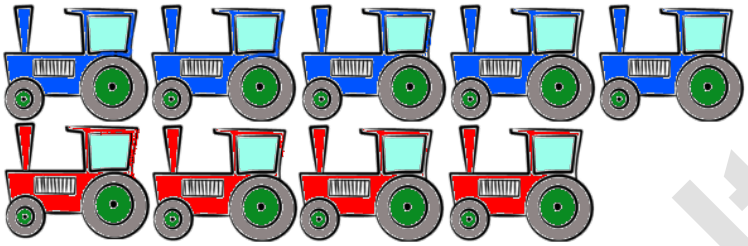

=

Aufgabe 3.

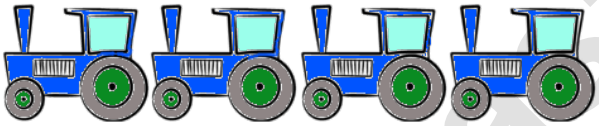

=

Aufgabe 4.

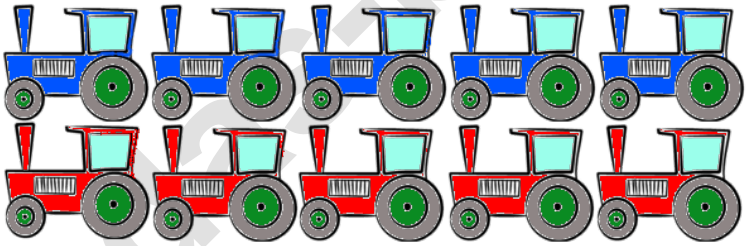

=

Aufgabe 5.

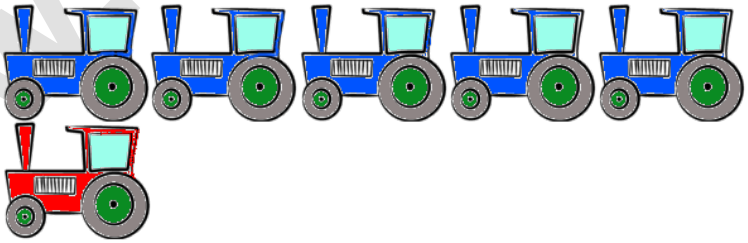

=

Aufgabe 6.

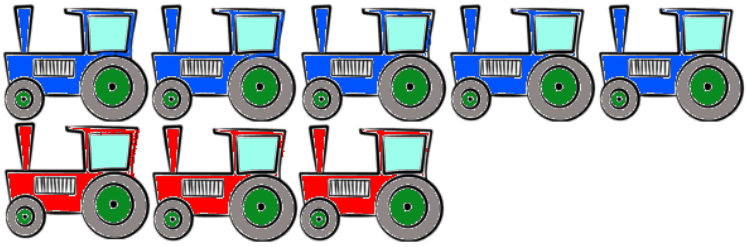

=

www.das-bastelteam.de

www.bin-dann-weg.de -> Ferienwohnungen und Ferienhäuser.
www.kleinanzeigen-und-annoncen.de -> Kostenlose Kleinanzeigen deutschlandweit.

Übungsaufgaben Rechnen mit Bildern.

Lösungen

Aufgabe 1:

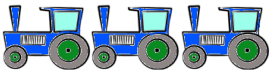

3

Aufgabe 2:

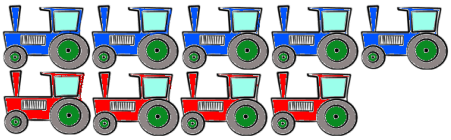

9

Aufgabe 3:

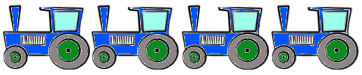

4

Aufgabe 4:

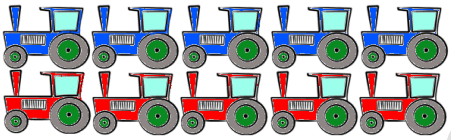

10

Aufgabe 5:

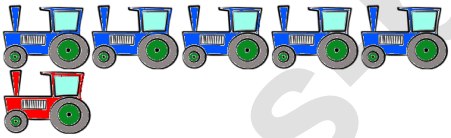

6

Aufgabe 6:

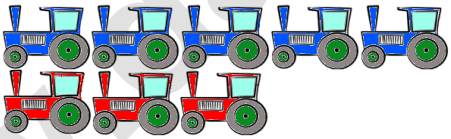

8

www.das-bastelteam.de