Übungsaufgaben Rechnen mit Bildern.

Name:	Klasse:	Datum:

Aufgabe 1.

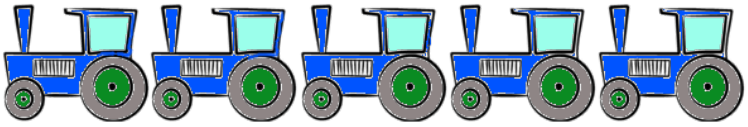

= ☐

Aufgabe 2.

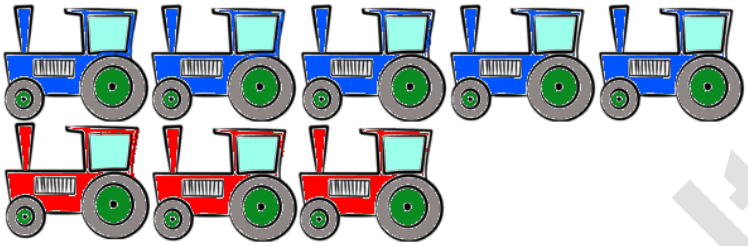

= ☐

Aufgabe 3.

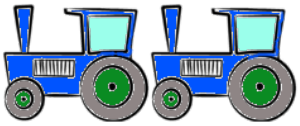

= ☐

Aufgabe 4.

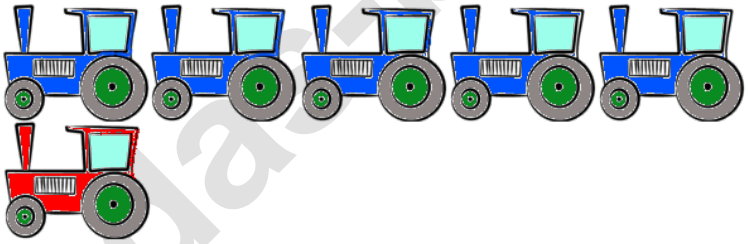

= ☐

Aufgabe 5.

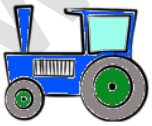

= ☐

Aufgabe 6.

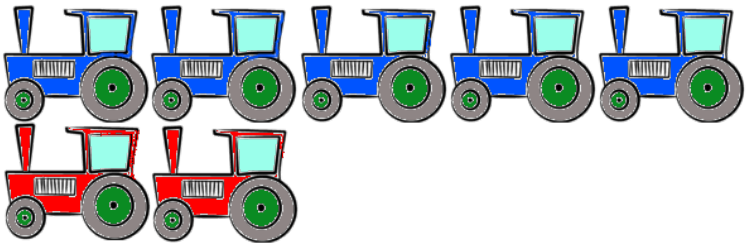

= ☐

www.das-bastelteam.de

www.bin-dann-weg.de -> Ferienwohnungen und Ferienhäuser.
www.kleinanzeigen-und-annoncen.de -> Kostenlose Kleinanzeigen deutschlandweit.

Übungsaufgaben Rechnen mit Bildern.

Lösungen

Aufgabe 1:

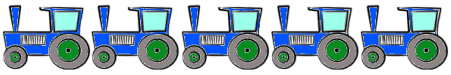

5

Aufgabe 2:

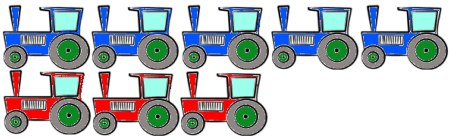

8

Aufgabe 3:

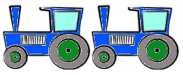

2

Aufgabe 4:

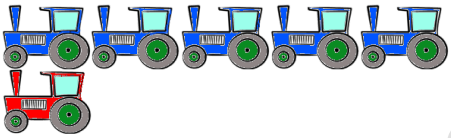

6

Aufgabe 5:

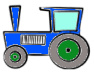

1

Aufgabe 6:

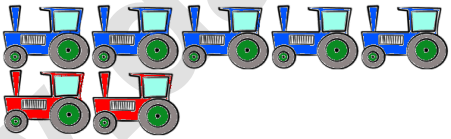

7

www.das-bastelteam.de

www.bin-dann-weg.de -> Ferienwohnungen und Ferienhäuser.
www.kleinanzeigen-und-annoncen.de -> Kostenlose Kleinanzeigen deutschlandweit.