Übungsaufgaben Rechnen mit Bildern.

Name:	Klasse:	Datum:

Aufgabe 1.

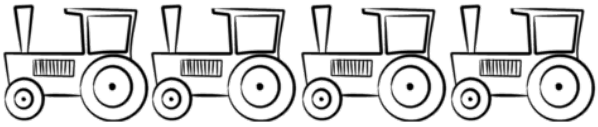

= ☐

Aufgabe 2.

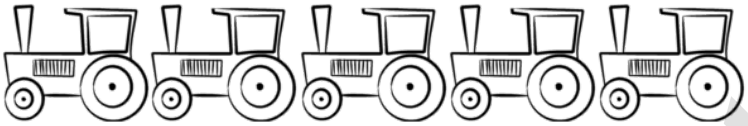

= ☐

Aufgabe 3.

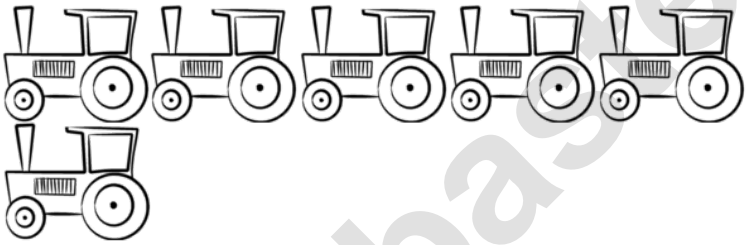

= ☐

Aufgabe 4.

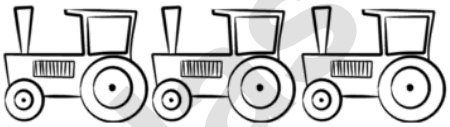

= ☐

Aufgabe 5.

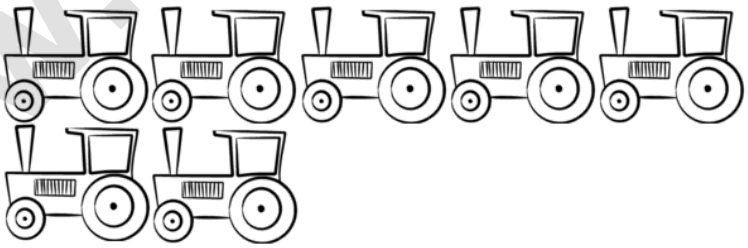

= ☐

Aufgabe 6.

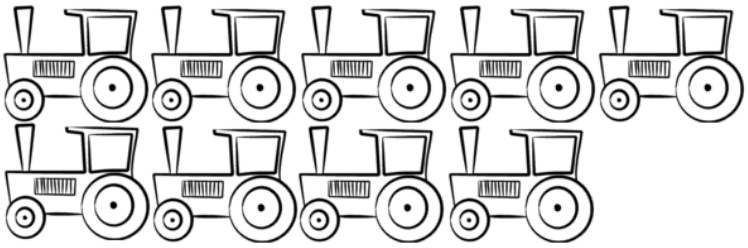

= ☐

www.das-bastelteam.de

www.bin-dann-weg.de -> Ferienwohnungen und Ferienhäuser.
www.kleinanzeigen-und-annoncen.de -> Kostenlose Kleinanzeigen deutschlandweit.

Übungsaufgaben Rechnen mit Bildern.

Lösungen

Aufgabe 1: 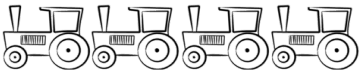

4

Aufgabe 2: 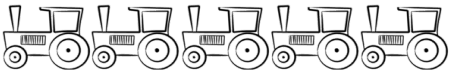

5

Aufgabe 3: 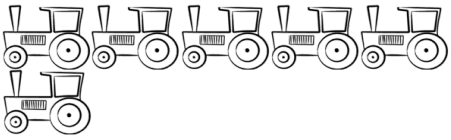

6

Aufgabe 4: 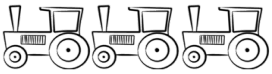

3

Aufgabe 5: 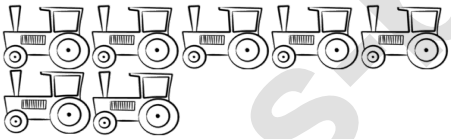

7

Aufgabe 6: 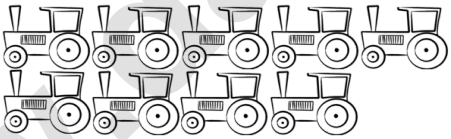

9

www.das-bastelteam.de

www.bin-dann-weg.de -> Ferienwohnungen und Ferienhäuser.
www.kleinanzeigen-und-annoncen.de -> Kostenlose Kleinanzeigen deutschlandweit.