Übungsaufgaben Rechnen mit Bildern.

| Name: | Klasse: | Datum: |
|---|---|---|

**Aufgabe 1.**

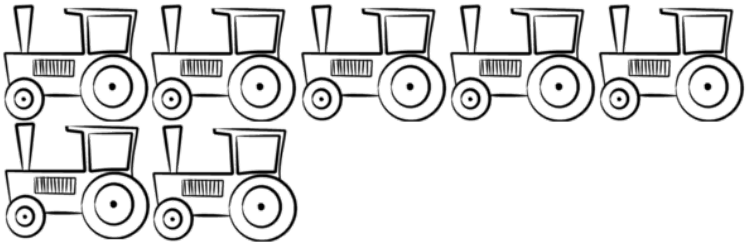

+

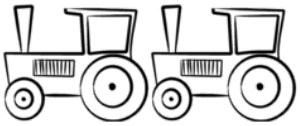

=

**Aufgabe 2.**

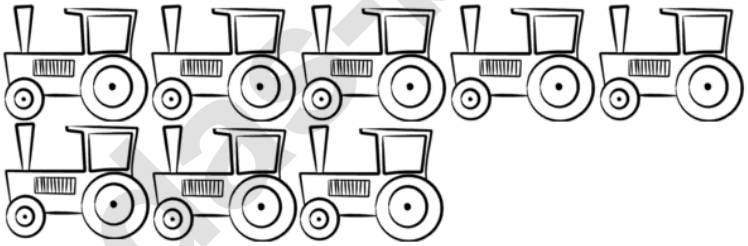

+

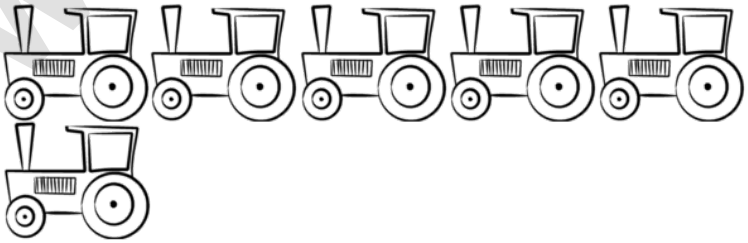

=

www.das-bastelteam.de

www.bin-dann-weg.de -> Ferienwohnungen und Ferienhäuser.
www.kleinanzeigen-und-annoncen.de -> Kostenlose Kleinanzeigen deutschlandweit.

Übungsaufgaben Rechnen mit Bildern.

**Lösungen**

**Aufgabe 1:**

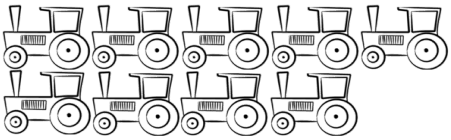

**9**

**Aufgabe 2:**

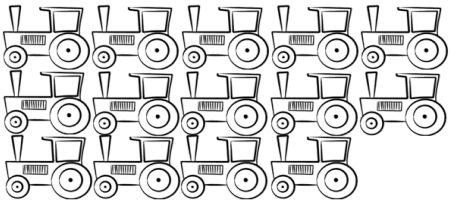

**14**

www.das-bastelteam.de

*www.bin-dann-weg.de -> Ferienwohnungen und Ferienhäuser.*
*www.kleinanzeigen-und-annoncen.de -> Kostenlose Kleinanzeigen deutschlandweit.*