Übungsaufgaben Rechnen mit Bildern.

Name:	Klasse:	Datum:

Aufgabe 1.

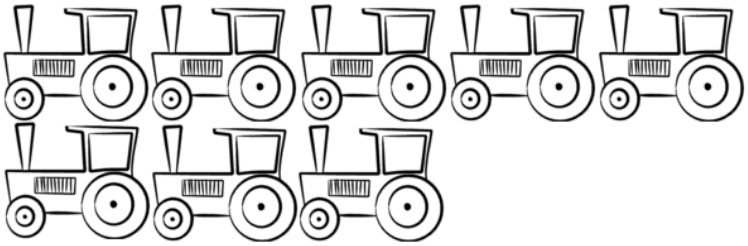

+

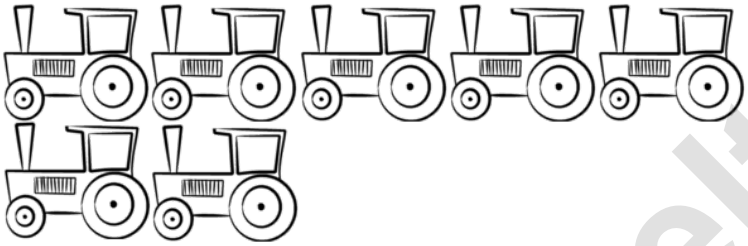

=

Aufgabe 2.

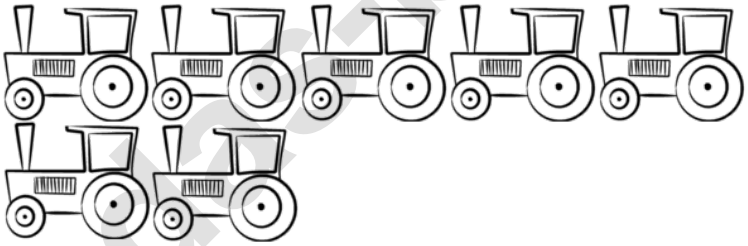

+

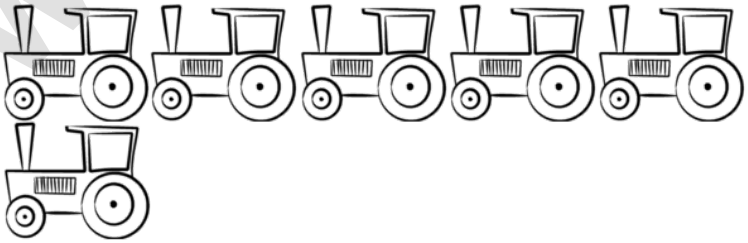

=

www.das-bastelteam.de

www.bin-dann-weg.de -> Ferienwohnungen und Ferienhäuser.
www.kleinanzeigen-und-annoncen.de -> Kostenlose Kleinanzeigen deutschlandweit.

Übungsaufgaben Rechnen mit Bildern.

Lösungen

Aufgabe 1:

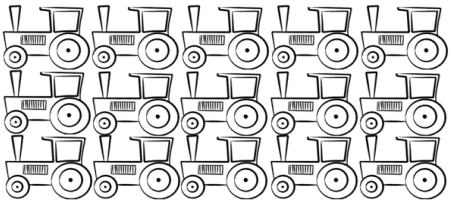

15

Aufgabe 2:

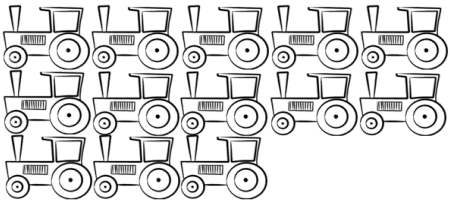

13

www.das-bastelteam.de

www.bin-dann-weg.de -> Ferienwohnungen und Ferienhäuser.
www.kleinanzeigen-und-annoncen.de -> Kostenlose Kleinanzeigen deutschlandweit.