Rechenhäuser.

Name:	Klasse:	Datum:

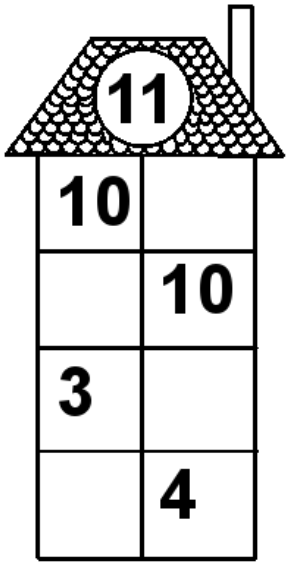

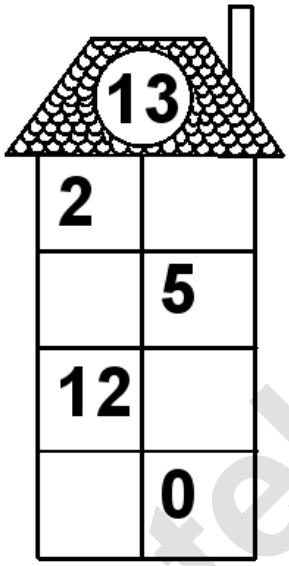

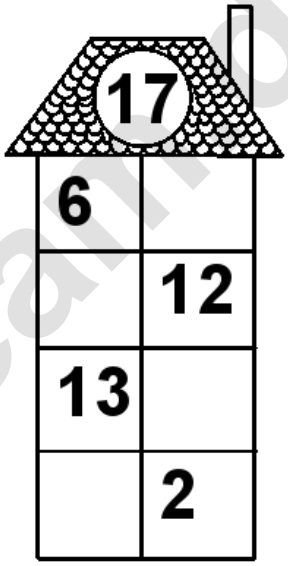

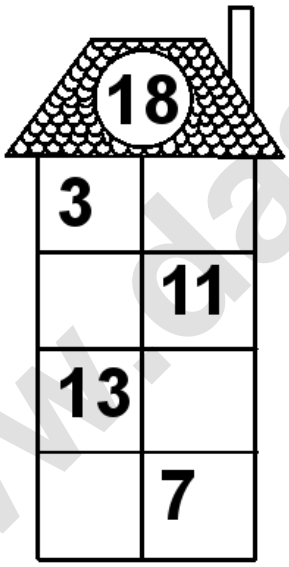

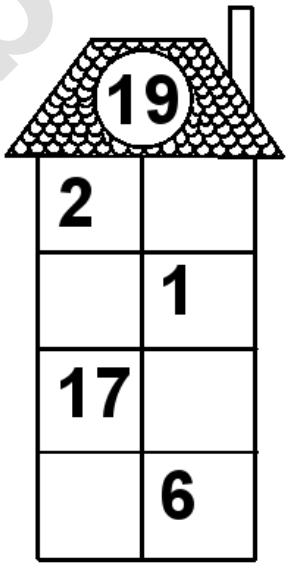

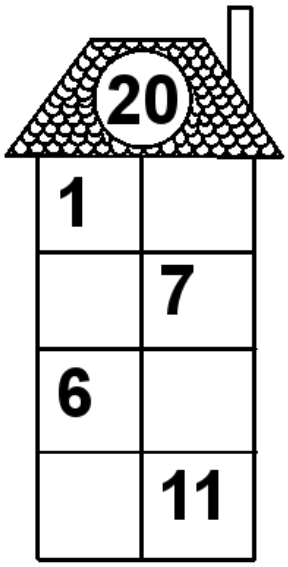

www.das-bastelteam.de

Rechenhäuser.

Lösungen

11

10	1
1	10
3	8
7	4

13

2	11
8	5
12	1
13	0

17

6	11
5	12
13	4
15	2

18

3	15
7	11
13	5
11	7

19

2	17
18	1
17	2
13	6

20

1	19
13	7
6	14
9	11

www.das-bastelteam.de

www.bin-dann-weg.de -> Ferienwohnungen und Ferienhäuser.
www.kleinanzeigen-und-annoncen.de -> Kostenlose Kleinanzeigen deutschlandweit.