Rechenhäuser.

Name:	Klasse:	Datum:

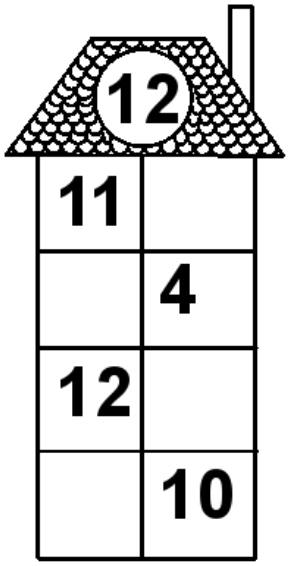

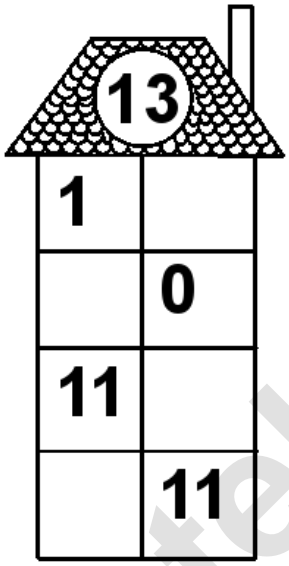

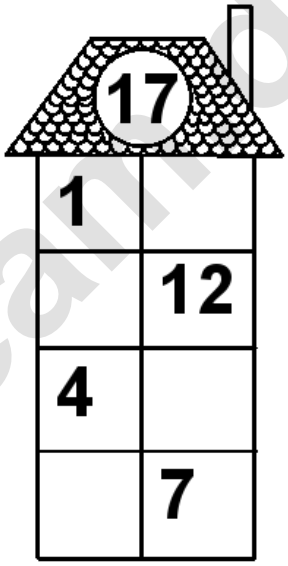

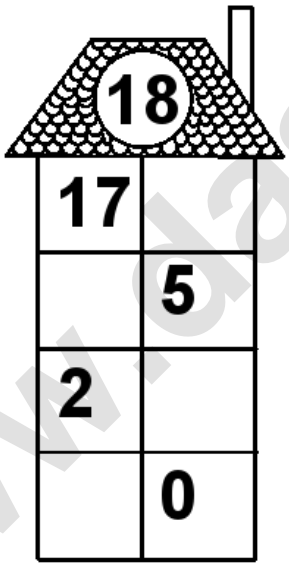

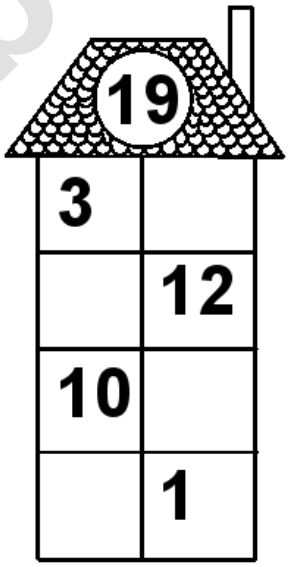

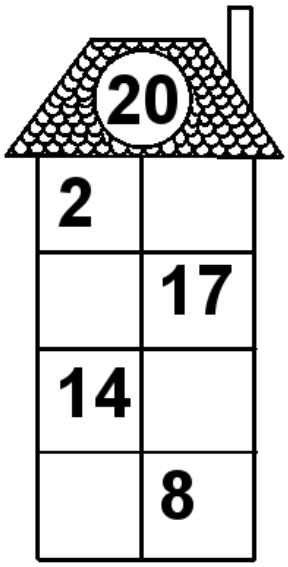

www.das-bastelteam.de

Rechenhäuser.

Lösungen

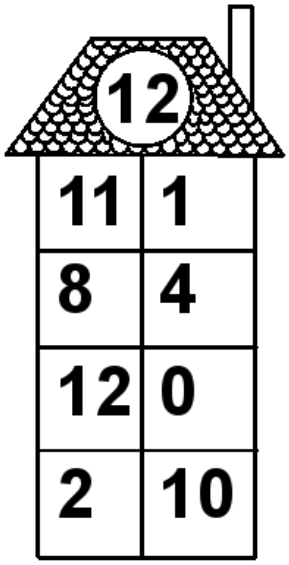

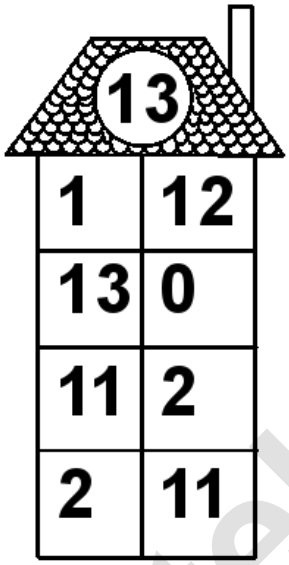

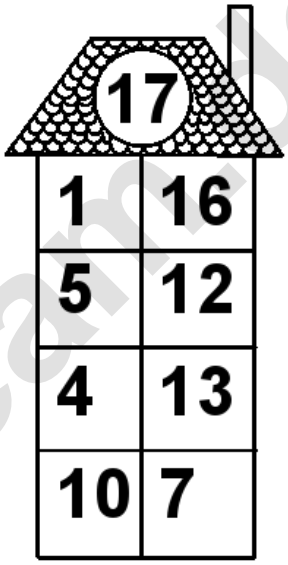

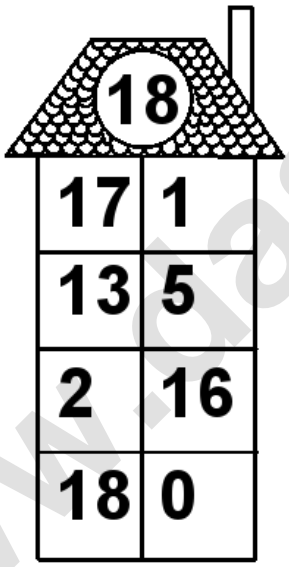

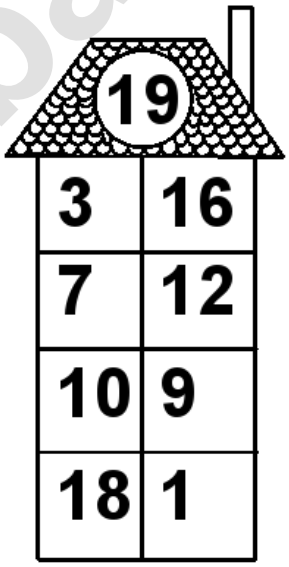

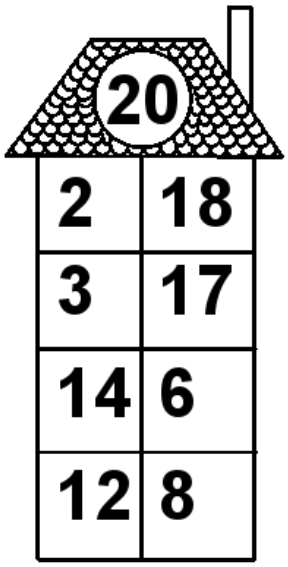

www.das-bastelteam.de

www.bin-dann-weg.de -> Ferienwohnungen und Ferienhäuser.
www.kleinanzeigen-und-annoncen.de -> Kostenlose Kleinanzeigen deutschlandweit.